Name _____

Using Counters to Add

PS 2-2

Use the picture to answer the question.
Write **more** or **less.**

1.

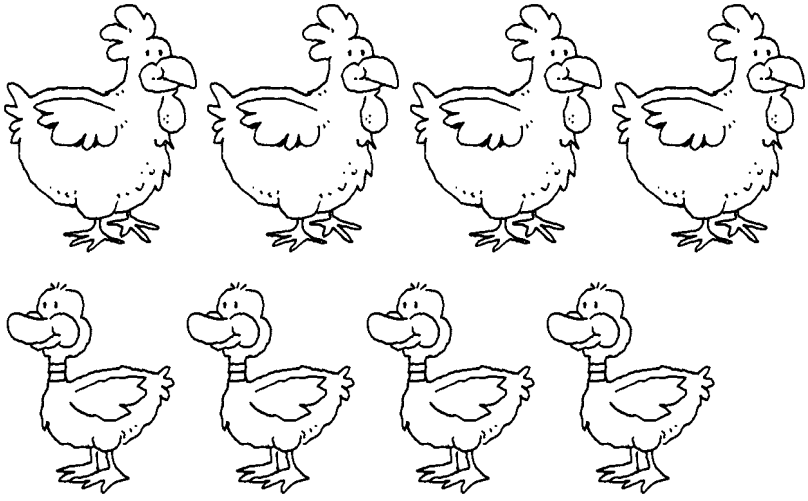

Is the sum of 4 and 4 more or less than 5?

_____

2.

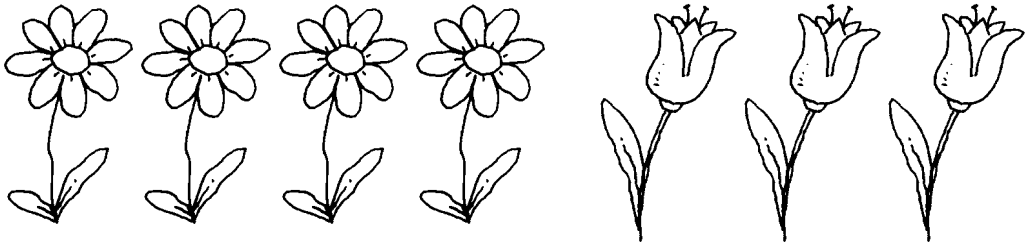

Is the sum of 4 and 3 more or less than 6?

_____

3.

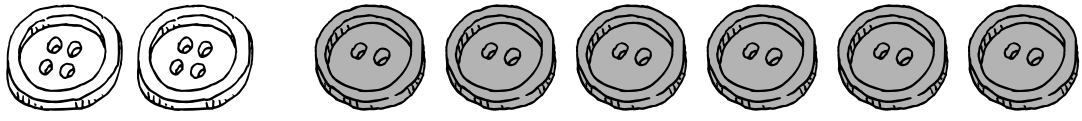

Is the sum of 2 and 6 more or less than 9?

_____

© Pearson Education, Inc. 1